Homeschool.com
Welcoming · Inspiring · Life-changing

Name _____ **Date** _____

VEGETABLE GRAPH

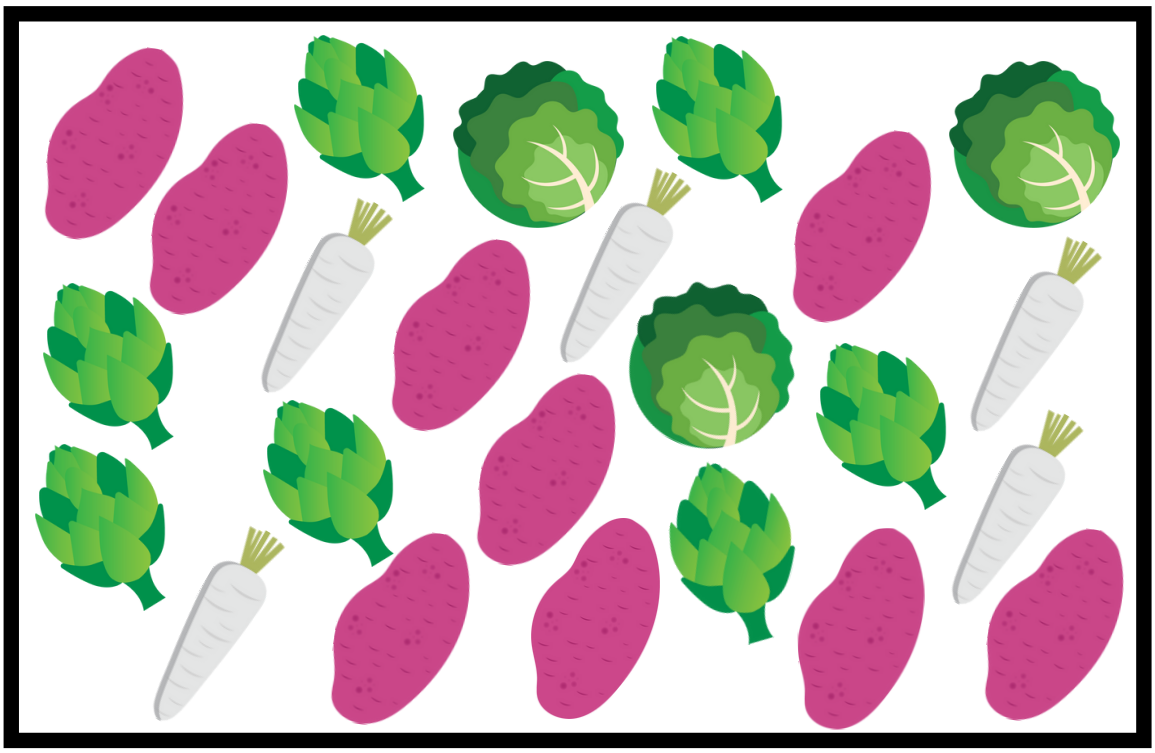

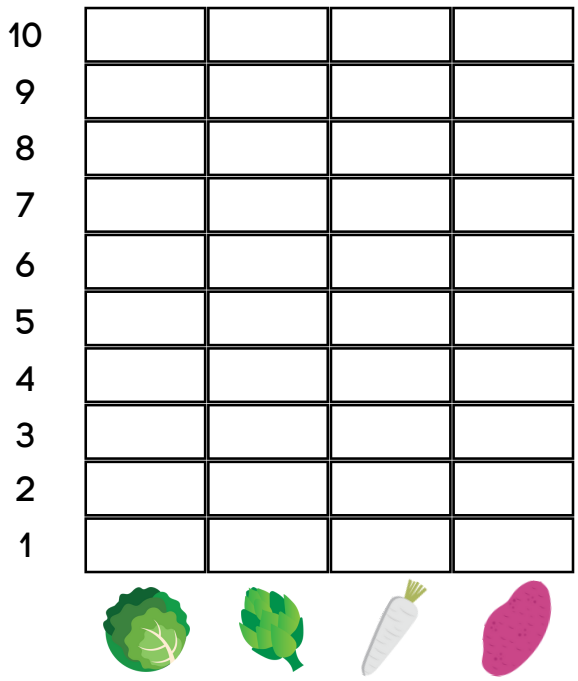

Find and graph the items listed. Then answer the questions below.

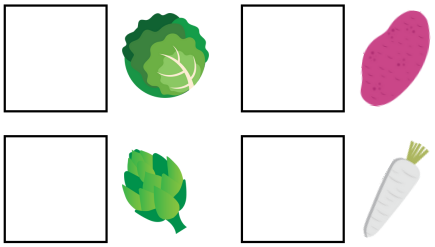

How many of each?

Which item did you find the most of?

_____

Which item did you find the least of?

_____

Homeschool.com
Welcoming · Inspiring · Life-changing

Name _____ **Date** _____

VEGETABLE GRAPH

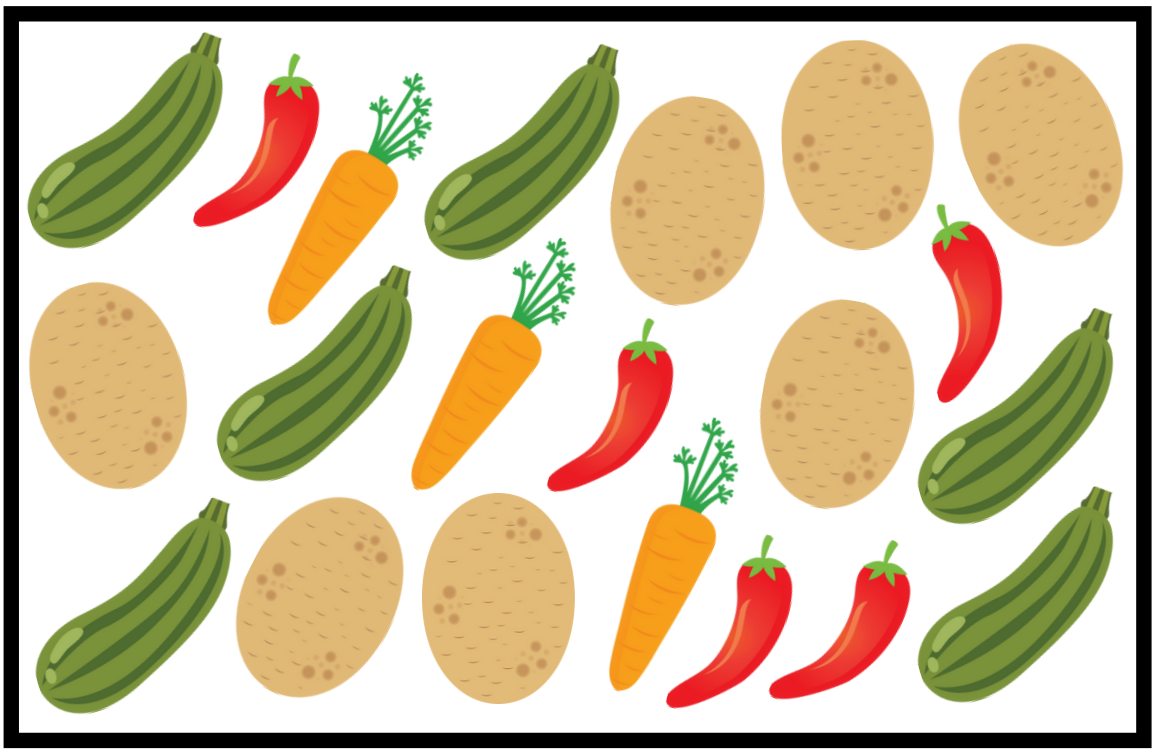

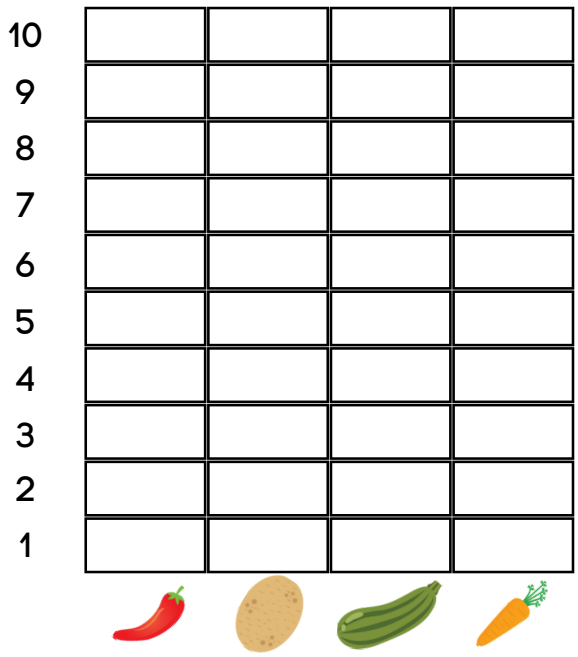

Find and graph the items listed. Then answer the questions below.

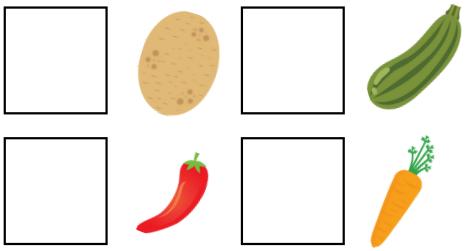

How many of each?

Which item did you find the most of?

_____

Which item did you find the least of?

_____